NAME _____ DATE _____

Making Matches (I)

☐ Glue the number 1 or 2.

1.

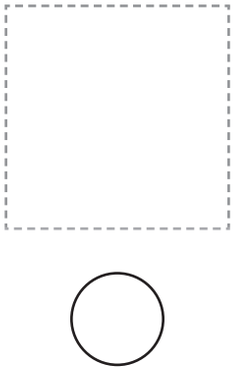

2.

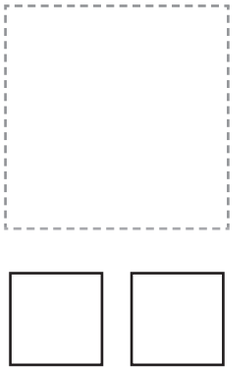

3.

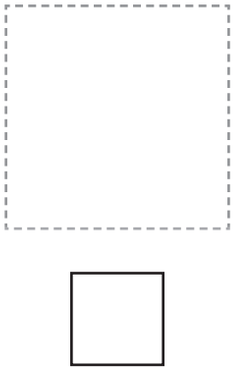

4.

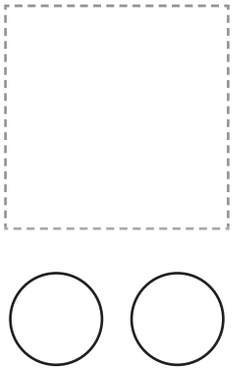

5.

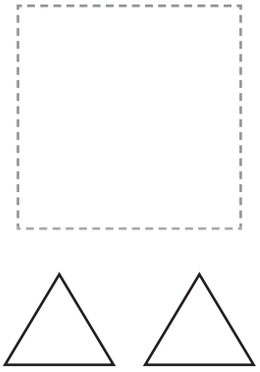

6.

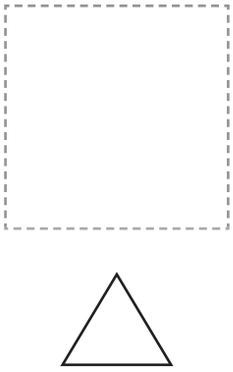

COPYRIGHT © 2017 JUMP MATH: TO BE COPIED.

CA K.1 BLM Unit 1 C p59-90 V3.indd 59 10/03/2017 9:43:37 AM

NAME _____ DATE _____

Making Matches (2)

☐ Glue a picture of 1 or 2.

7.

1

8.

2

9.

2

10.

1

11.

1

12.

2

COPYRIGHT © 2017 JUMP MATH: TO BE COPIED.

CA K.1 BLM Unit 1 C p59-90 V3.indd 60 10/03/2017 9:43:37 AM

NAME _____ DATE _____

Making Matches (3)

☐ Glue the number 1, 2, or 3.

13.

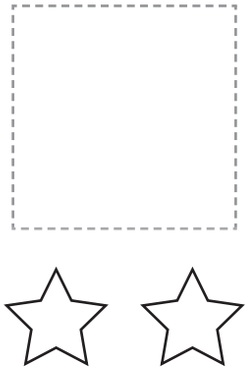

14.

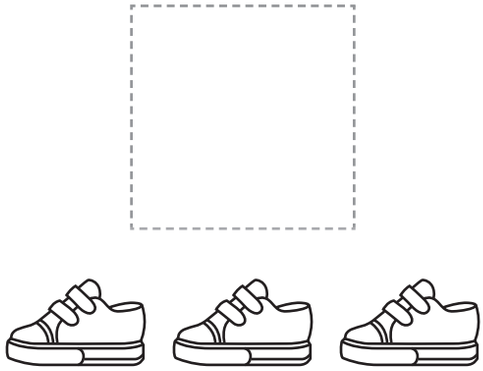

15.

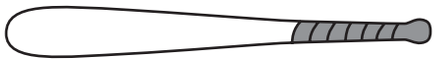

16.

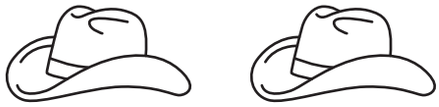

17.

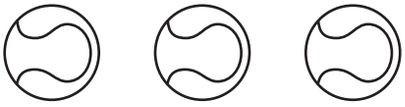

18.

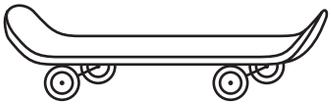

COPYRIGHT © 2017 JUMP MATH: TO BE COPIED.

CA K.1 BLM Unit 1 C p59-90 V3.indd 61 10/03/2017 9:43:40 AM

NAME _____ DATE _____

Making Matches (4)

☐ Glue a picture of 1, 2, or 3.

19.

3

20.

1

21.

2

22.

3

23.

1

24.

2

COPYRIGHT © 2017 JUMP MATH: TO BE COPIED.

CA K.1 BLM Unit 1 C p59-90 V3.indd 62 10/03/2017 9:43:40 AM

NAME _____ DATE _____

Making Matches (5)

☐ Glue the number 1, 2, 3, or 4.

25.

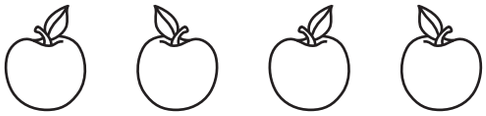

26.

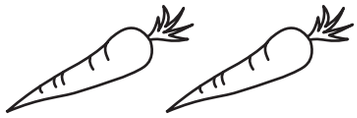

27.

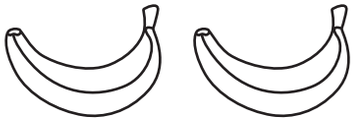

28.

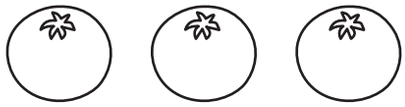

29.

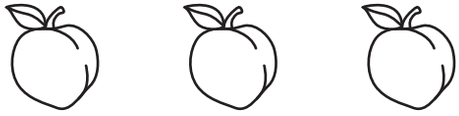

30.

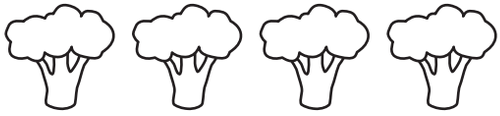

COPYRIGHT © 2017 JUMP MATH: TO BE COPIED.

CA K.1 BLM Unit 1 C p59-90 V3.indd 63 10/03/2017 9:43:43 AM

NAME _____ DATE _____

Making Matches (6)

☐ Glue a picture of 1, 2, 3, or 4.

31.

1

32.

4

33.

3

34.

2

35.

4

36.

3

COPYRIGHT © 2017 JUMP MATH: TO BE COPIED.

CA K.1 BLM Unit 1 C p59-90 V3.indd 64 10/03/2017 9:43:44 AM

NAME _____ DATE _____

Making Matches (7)

☐ Glue the number 1, 2, 3, 4, or 5.

37.

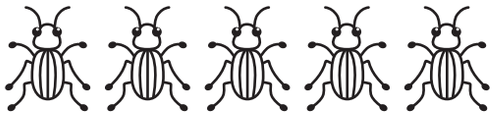

38.

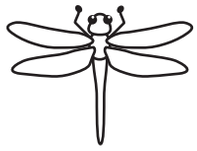

39.

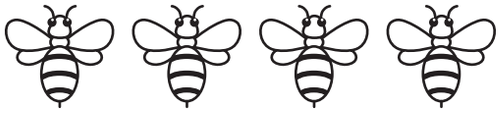

40.

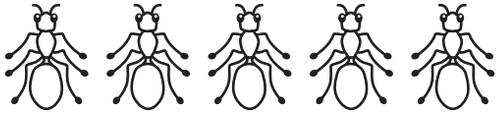

41.

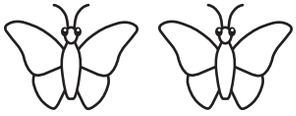

42.

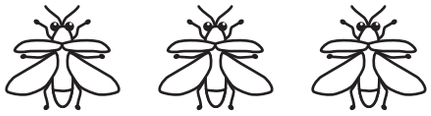

COPYRIGHT © 2017 JUMP MATH: TO BE COPIED.

CA K.1 BLM Unit 1 C p59-90 V3.indd 65 10/03/2017 9:43:47 AM

NAME _____ DATE _____

Making Matches (8)

☐ Glue a picture of 1, 2, 3, 4, or 5.

43.

3

44.

5

45.

5

46.

4

47.

2

48.

1

COPYRIGHT © 2017 JUMP MATH: TO BE COPIED.

CA K.1 BLM Unit 1 C p59-90 V3.indd 66 10/03/2017 9:43:47 AM

NAME _____ DATE _____

Making the Same Shape

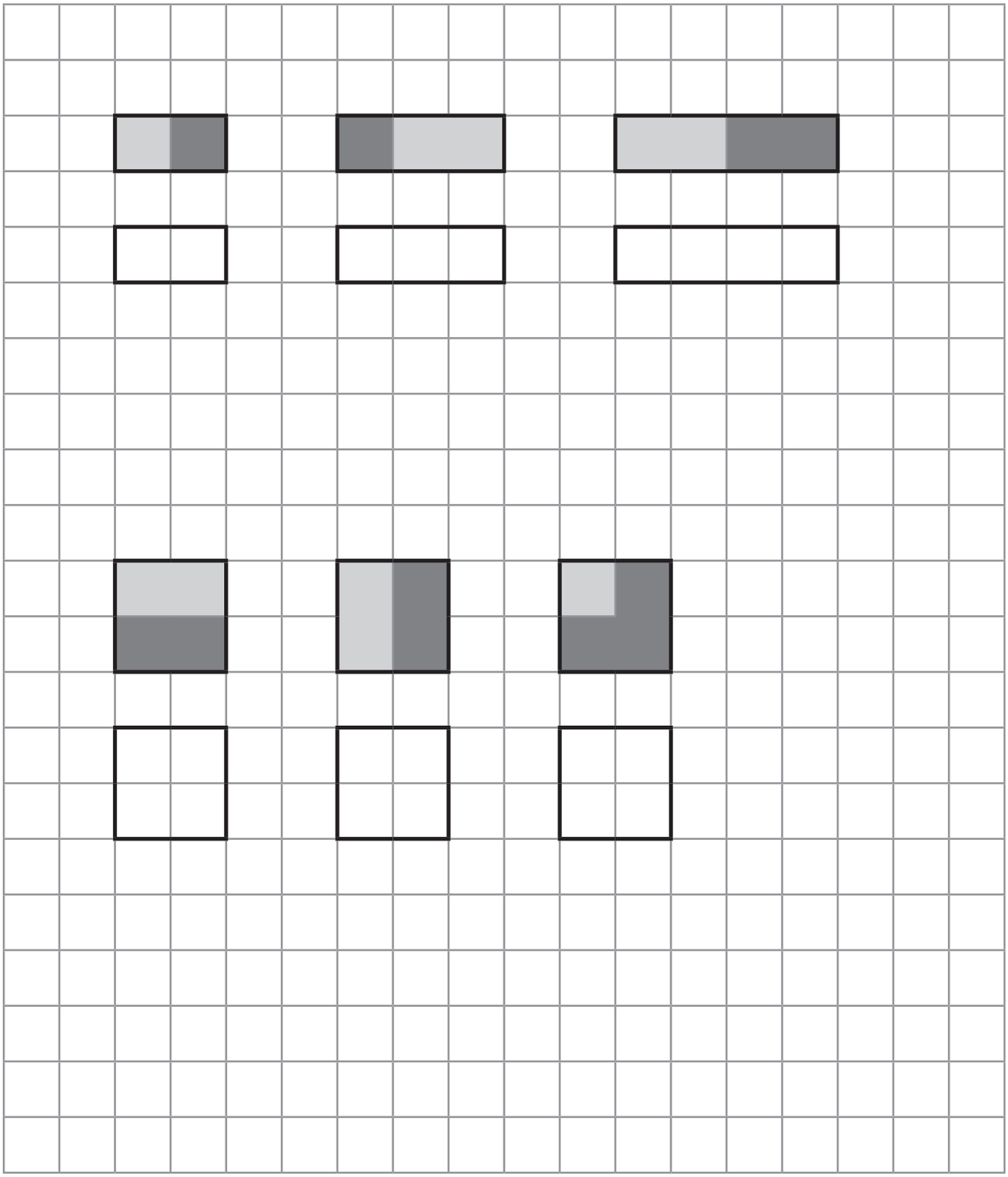

☐ Use 2 colours to make the same shape.

COPYRIGHT © 2017 JUMP MATH: TO BE COPIED.

CA K.1 BLM Unit 1 C p59-90 V3.indd 67 10/03/2017 9:43:47 AM

NAME _____ DATE _____

What Is Different? (I)

☐ Colour what is different.

1.

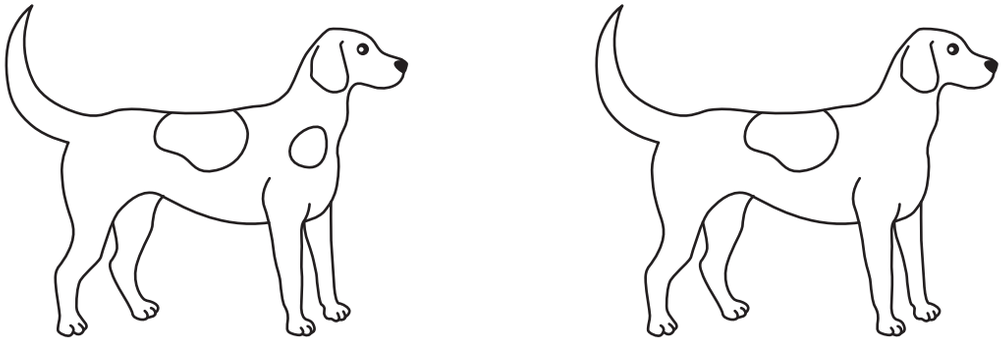

2.

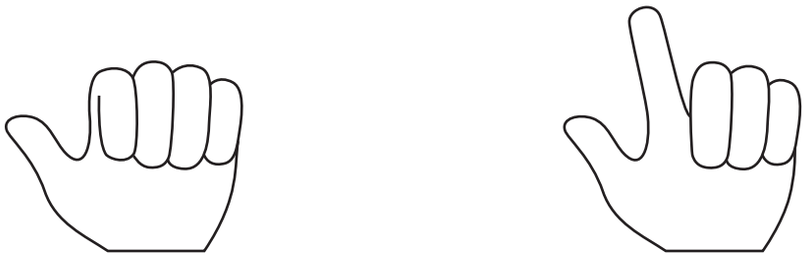

3.

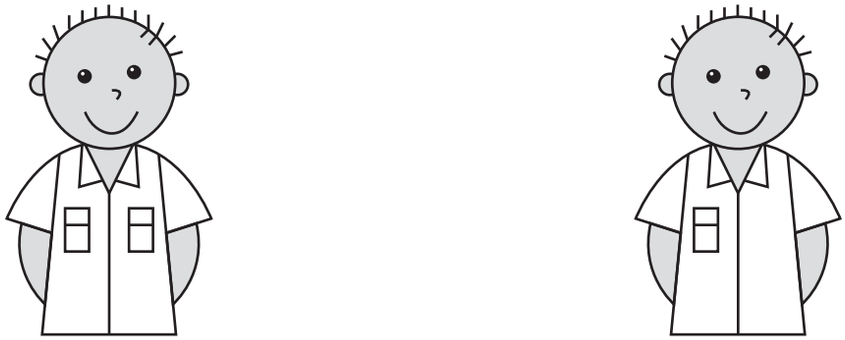

COPYRIGHT © 2017 JUMP MATH: TO BE COPIED.

CA K.1 BLM Unit 1 C p59-90 V3.indd 68 10/03/2017 9:43:49 AM

NAME _____ DATE _____

What Is Different? (2)

☐ Colour what is different.

4.

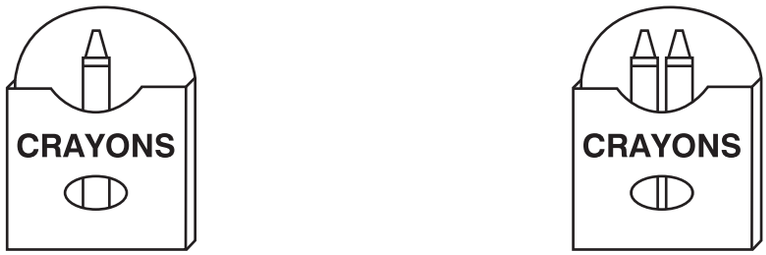

5.

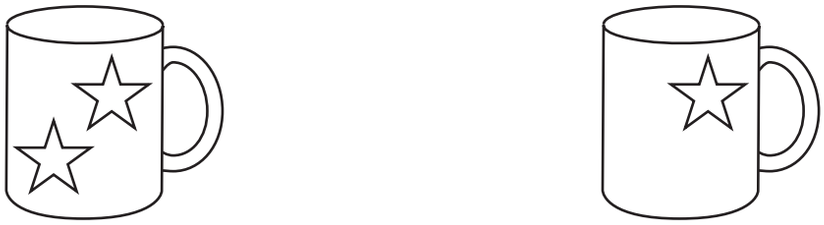

6.

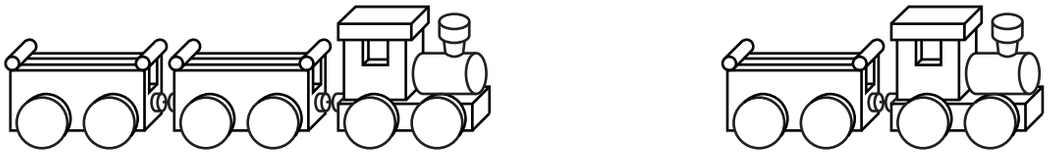

COPYRIGHT © 2017 JUMP MATH: TO BE COPIED.

CA K.1 BLM Unit 1 C p59-90 V3.indd 69 10/03/2017 9:43:50 AM

NAME _____ DATE _____

What Is Different? (3)

☐ Colour what is different.

7.

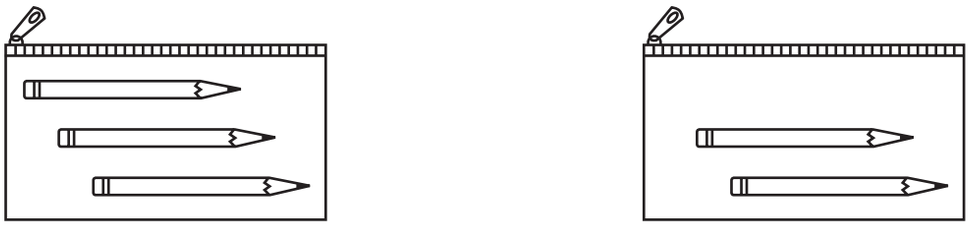

8.

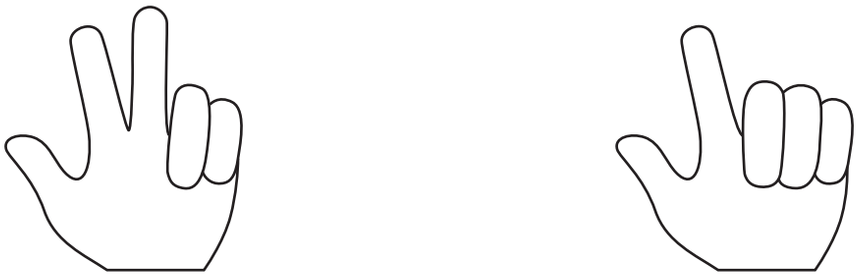

9.

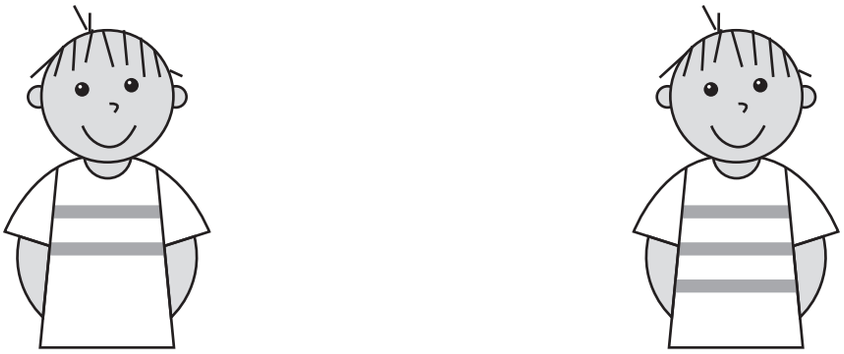

COPYRIGHT © 2017 JUMP MATH: TO BE COPIED.

CA K.1 BLM Unit 1 C p59-90 V3.indd 70 10/03/2017 9:43:51 AM

NAME _____ DATE _____

What Is Different? (4)

☐ Colour what is different.

10.

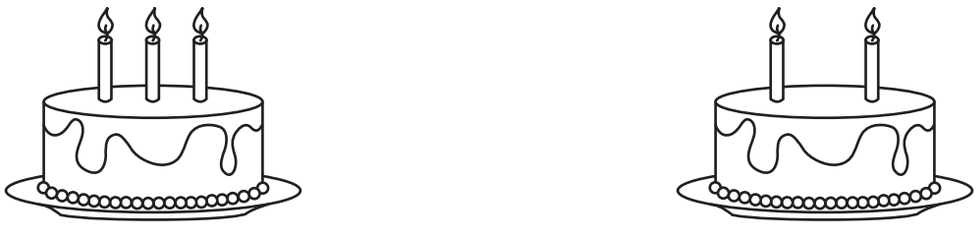

11.

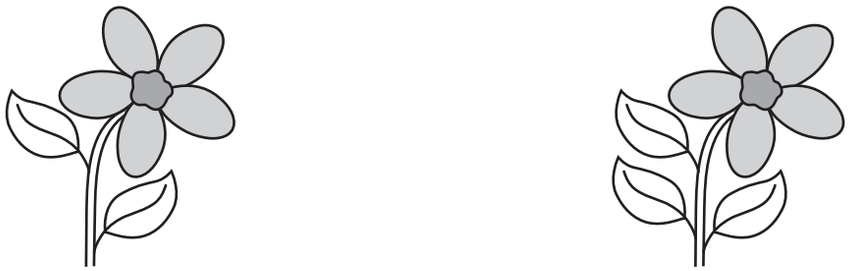

12.

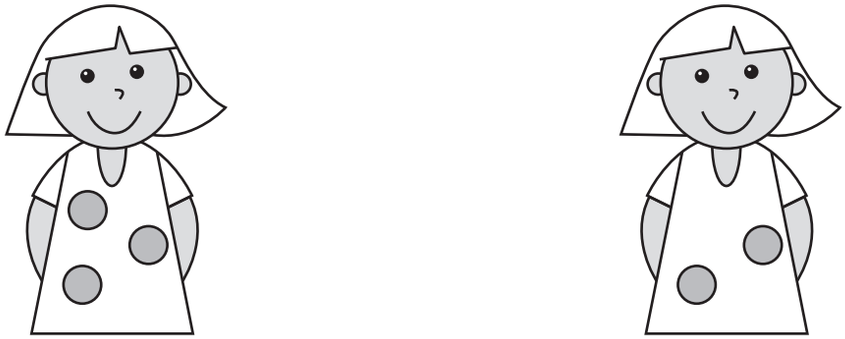

COPYRIGHT © 2017 JUMP MATH: TO BE COPIED.

CA K.1 BLM Unit 1 C p59-90 V3.indd 71 10/03/2017 9:43:53 AM

NAME _____ DATE _____

What Is Different? (5)

☐ Colour what is different.

13.

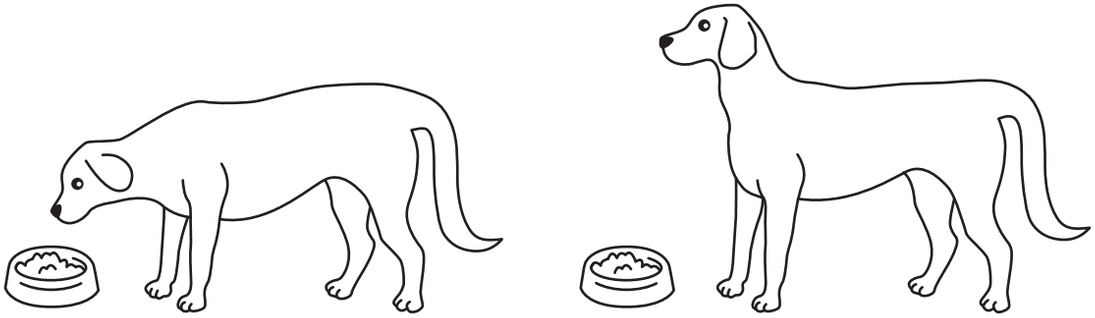

14.

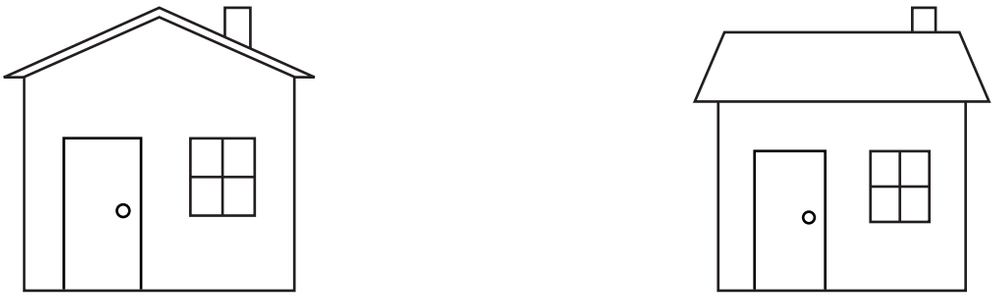

15.

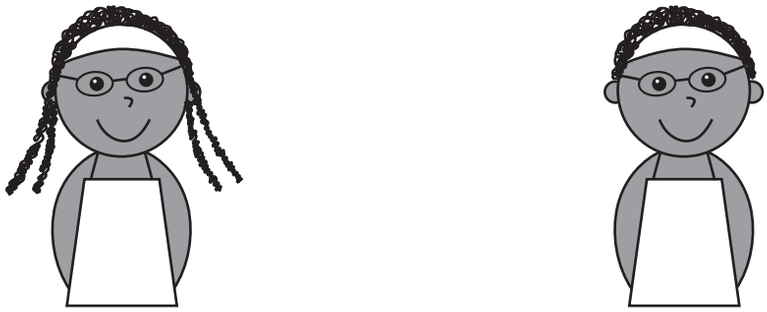

COPYRIGHT © 2017 JUMP MATH: TO BE COPIED.

CA K.1 BLM Unit 1 C p59-90 V3.indd 72 10/03/2017 9:43:54 AM

NAME _____ DATE _____

What Is Different? (6)

☐ Colour what is different.

16.

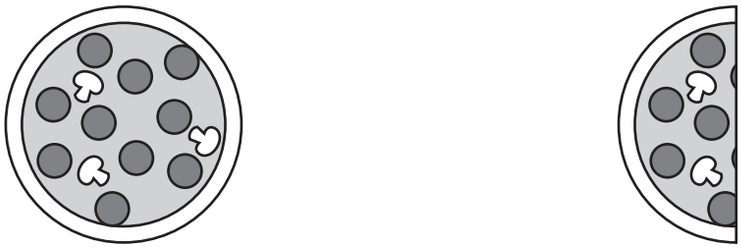

17.

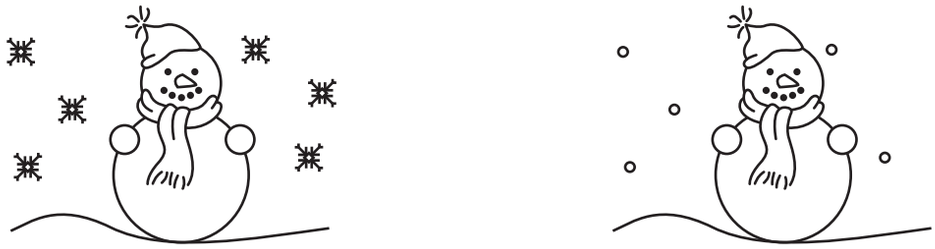

18.

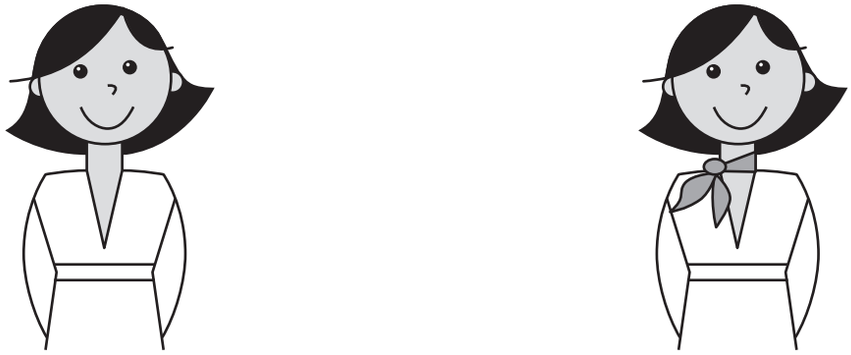

COPYRIGHT © 2017 JUMP MATH: TO BE COPIED.

CA K.1 BLM Unit 1 C p59-90 V3.indd 73 10/03/2017 9:43:55 AM

NAME _____ DATE _____

Colouring to Make 2

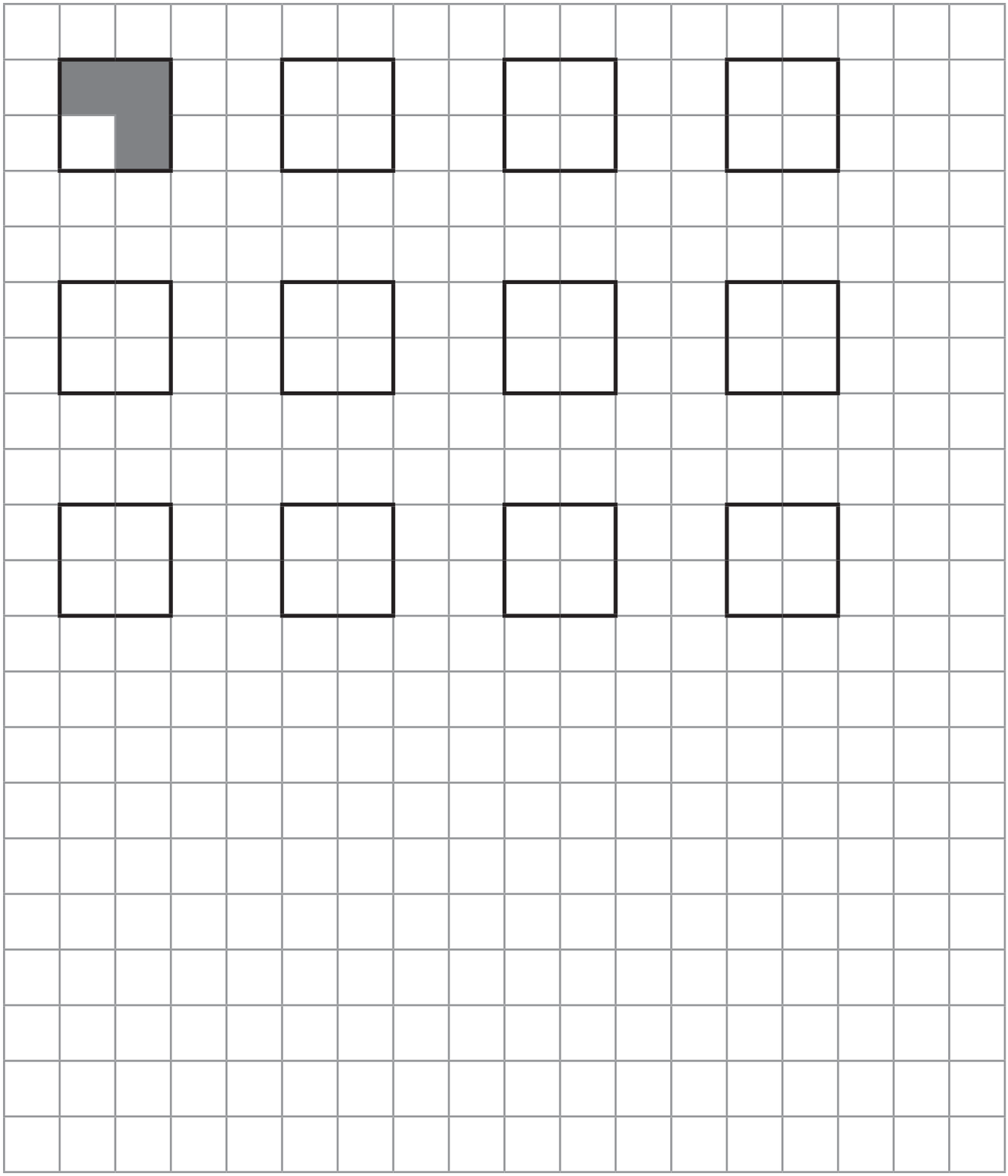

☐ Make 2 parts.

COPYRIGHT © 2017 JUMP MATH: TO BE COPIED.

CA K.1 BLM Unit 1 C p59-90 V3.indd 74 10/03/2017 9:43:56 AM

NAME _____ DATE _____

Colouring to Make 3

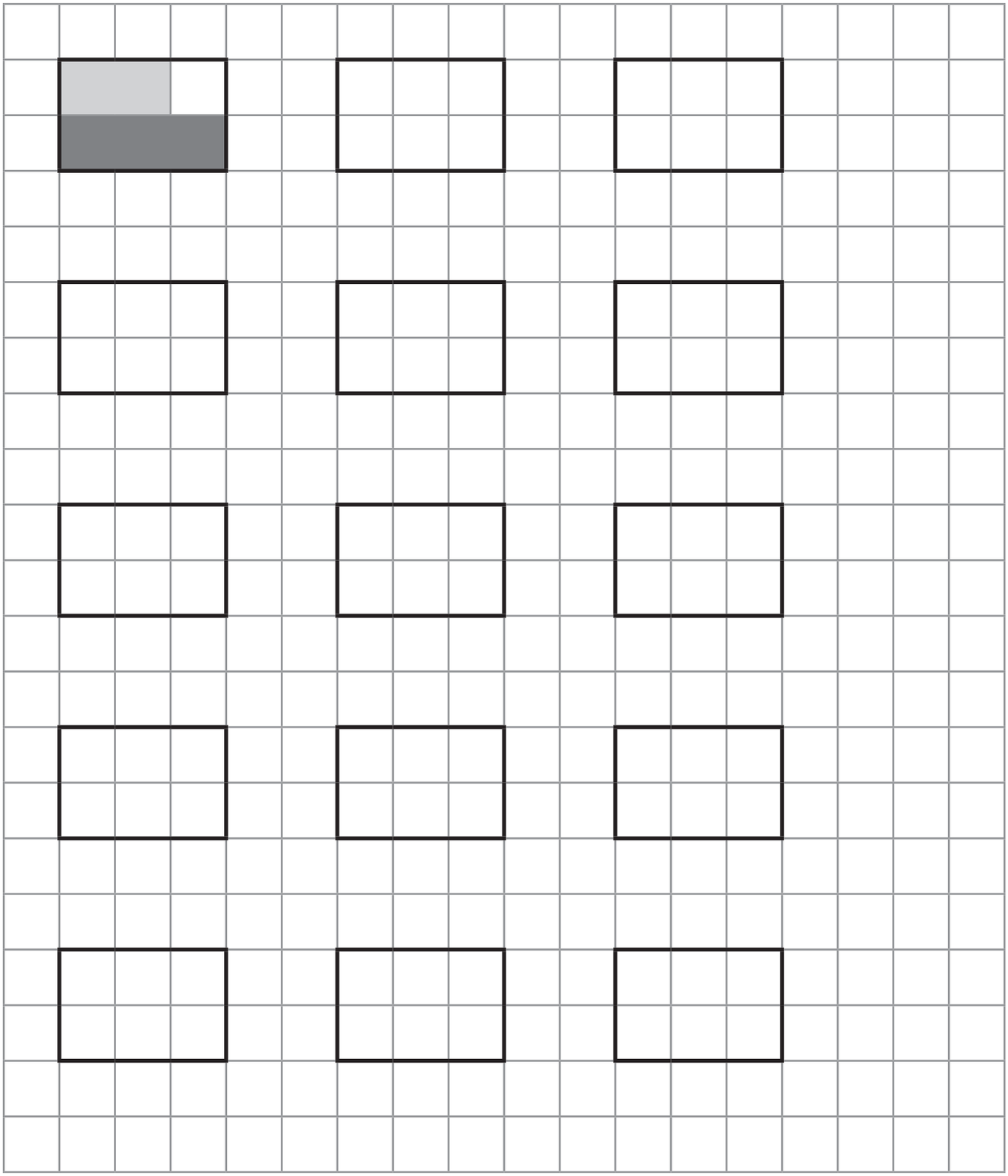

☐ Make 3 parts.

COPYRIGHT © 2017 JUMP MATH: TO BE COPIED.

CA K.1 BLM Unit 1 C p59-90 V3.indd 75 10/03/2017 9:43:56 AM

NAME _____ DATE _____

Counting

☐ Count.

1.

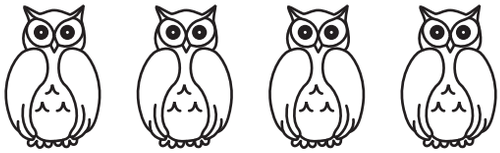

2.

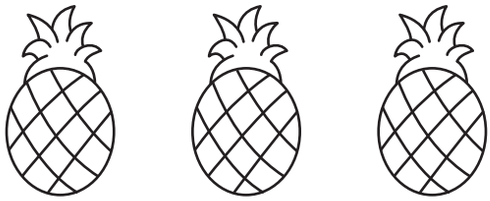

3.

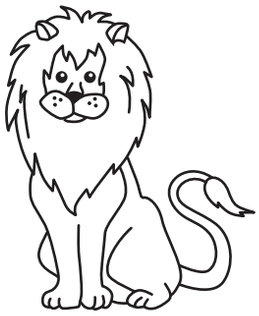

4.

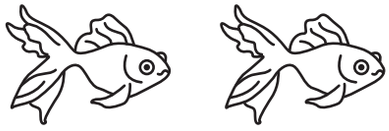

5.

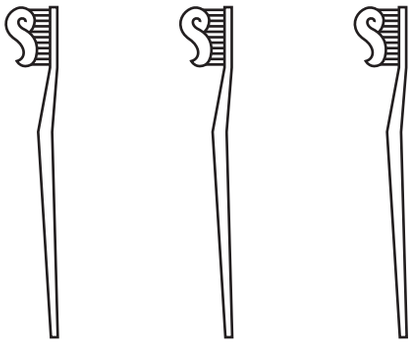

6.

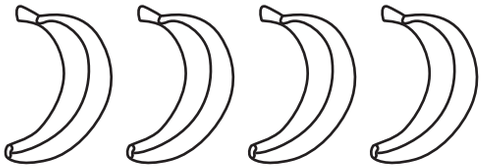

COPYRIGHT © 2017 JUMP MATH: TO BE COPIED.

CA K.1 BLM Unit 1 C p59-90 V3.indd 76 10/03/2017 9:44:01 AM

NAME _____ DATE _____

Counting Template (I)

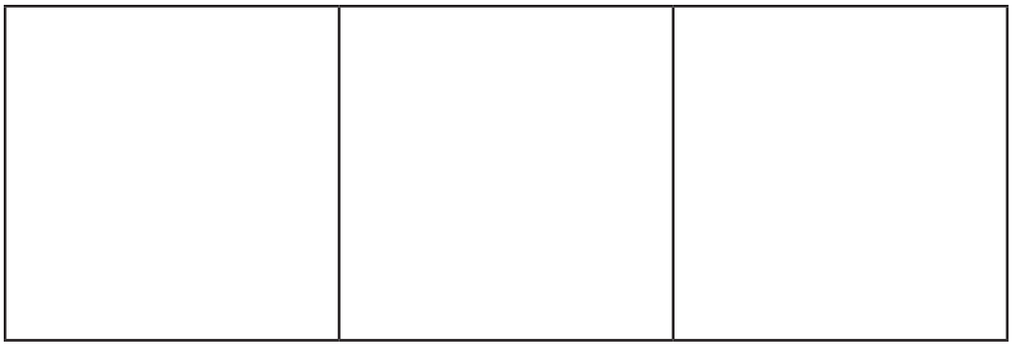

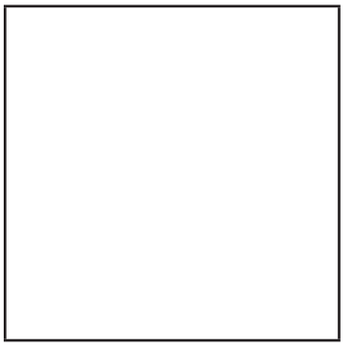

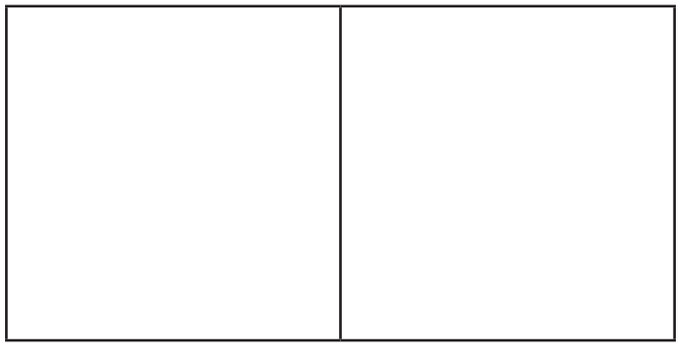

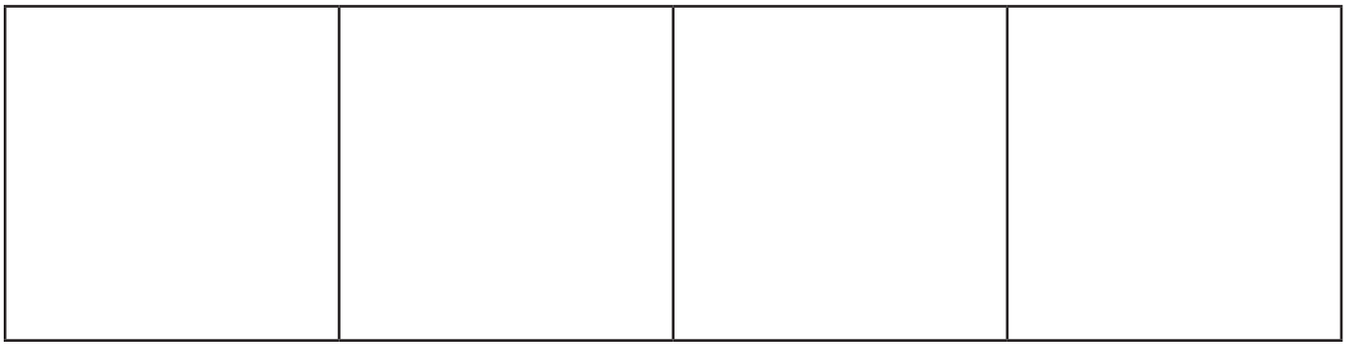

COPYRIGHT © 2017 JUMP MATH: TO BE COPIED.

CA K.1 BLM Unit 1 C p59-90 V3.indd 77 10/03/2017 9:44:01 AM

NAME _____ DATE _____

Counting Template (2)

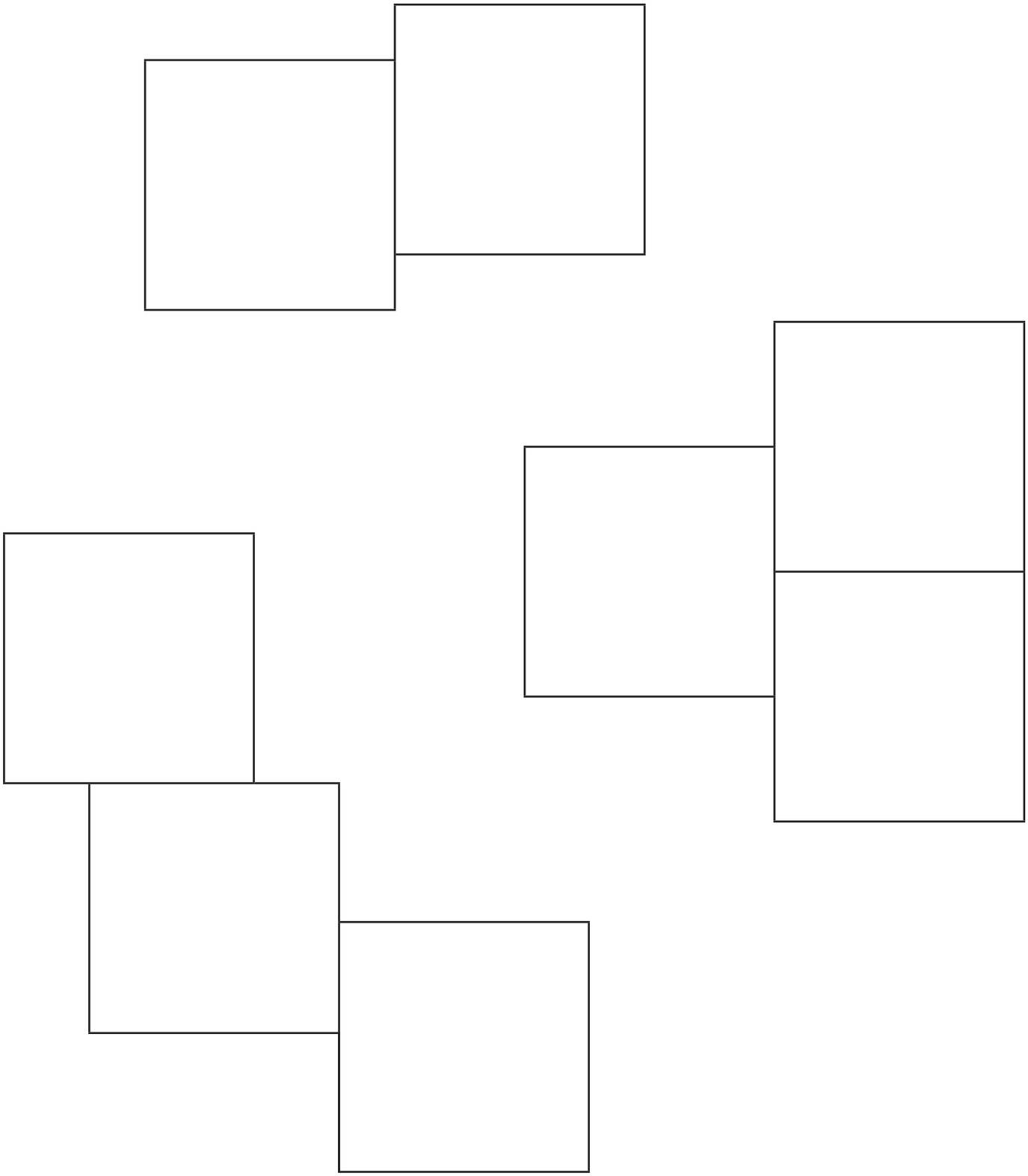

COPYRIGHT © 2017 JUMP MATH: TO BE COPIED.

CA K.1 BLM Unit 1 C p59-90 V3.indd 78 10/03/2017 9:44:01 AM

NAME _____ DATE _____

Groups of 2, 3, and 4

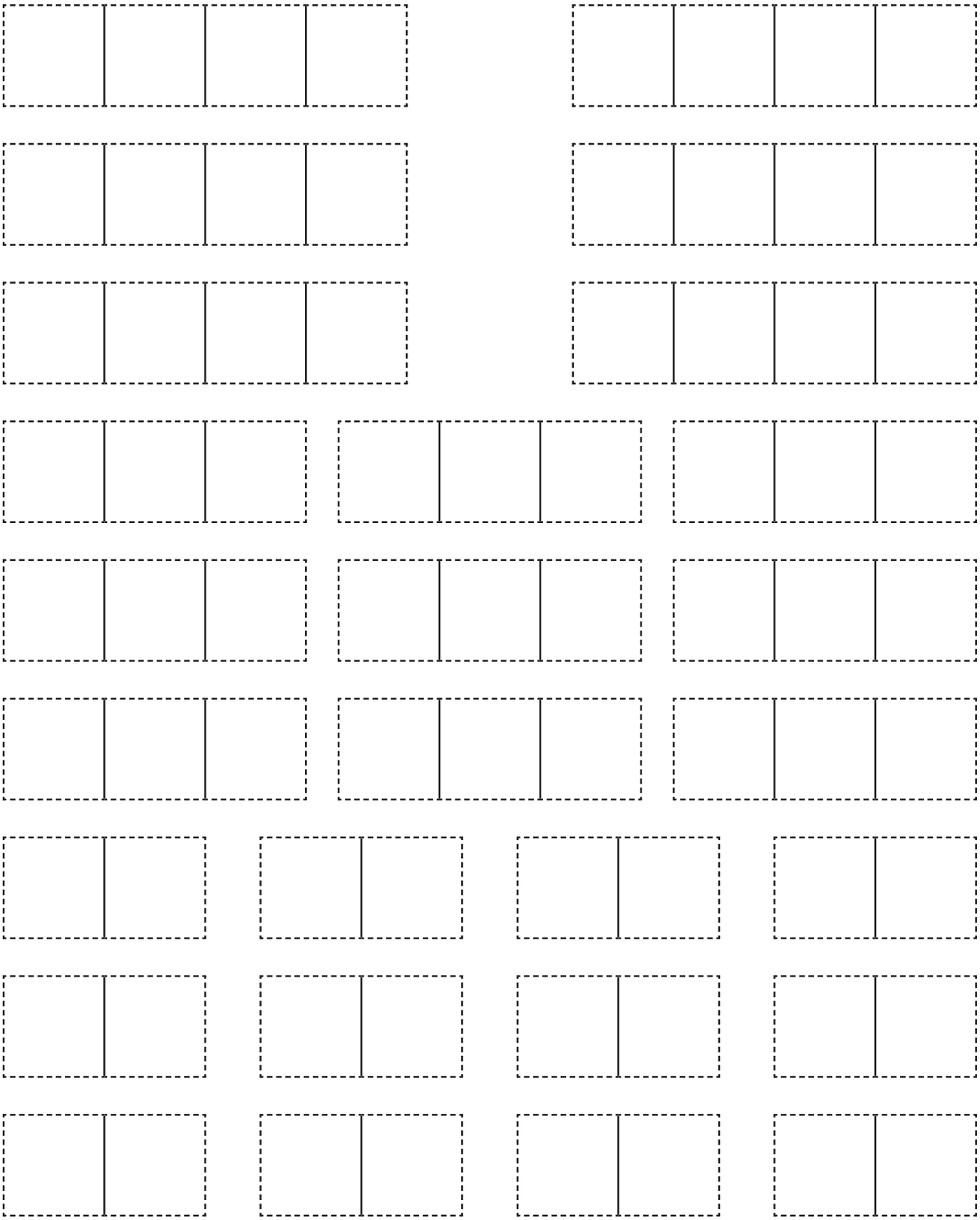

COPYRIGHT © 2017 JUMP MATH: TO BE COPIED.

CA K.1 BLM Unit 1 C p59-90 V3.indd 79 10/03/2017 9:44:01 AM

NAME _____ DATE _____

How Many? (I)

☐ Use ●. Count.

1.

1 2 3

2.

1 2 3

3.

1 2 3

4.

1 2 3

COPYRIGHT © 2017 JUMP MATH: TO BE COPIED.

CA K.1 BLM Unit 1 C p59-90 V3.indd 80 10/03/2017 9:44:01 AM

NAME _____ DATE _____

How Many? (2)

☐ Use ●. Count.

5.

1 2 3

6.

1 2 3

7.

1 2 3

8.

1 2 3

COPYRIGHT © 2017 JUMP MATH: TO BE COPIED.

CA K.1 BLM Unit 1 C p59-90 V3.indd 81 10/03/2017 9:44:01 AM

NAME _____ DATE _____

How Many? (3)

☐ Use ●. Count.

9.

1 2 3 4

10.

1 2 3 4

11.

1 2 3 4

12.

1 2 3 4

COPYRIGHT © 2017 JUMP MATH: TO BE COPIED.

CA K.1 BLM Unit 1 C p59-90 V3.indd 82 10/03/2017 9:44:01 AM

NAME _____ DATE _____

How Many? (4)

☐ Use ●. Count.

13.

1 2 3 4

14.

1 2 3 4

15.

1 2 3 4

16.

1 2 3 4

COPYRIGHT © 2017 JUMP MATH: TO BE COPIED.

CA K.1 BLM Unit 1 C p59-90 V3.indd 83 10/03/2017 9:44:01 AM

NAME _____ DATE _____

How Many? (5)

☐ Use ●. Count.

17.

1 2 3 4 5

18.

1 2 3 4 5

19.

1 2 3 4 5

20.

1 2 3 4 5

COPYRIGHT © 2017 JUMP MATH: TO BE COPIED.

CA K.1 BLM Unit 1 C p59-90 V3.indd 84 10/03/2017 9:44:01 AM

NAME _____ DATE _____

How Many? (6)

☐ Use ●. Count.

21.

1 2 3 4 5

22.

1 2 3 4 5

23.

1 2 3 4 5

24.

1 2 3 4 5

COPYRIGHT © 2017 JUMP MATH: TO BE COPIED.

CA K.1 BLM Unit 1 C p59-90 V3.indd 85 10/03/2017 9:44:01 AM

NAME _____ DATE _____

Joining the Black Dots

1.

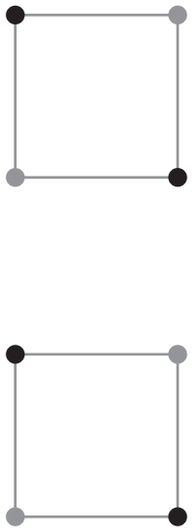

2.

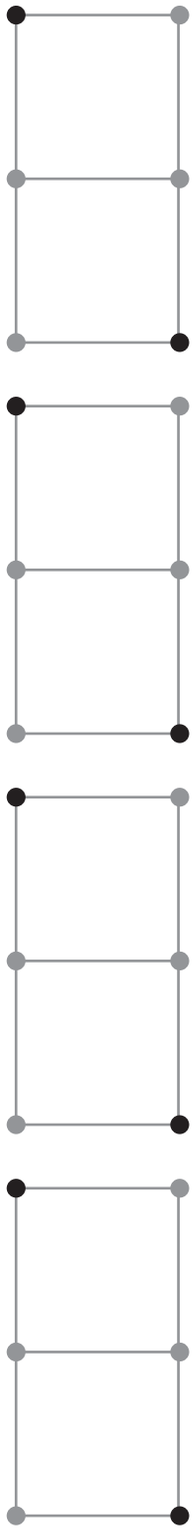

COPYRIGHT © 2017 JUMP MATH: TO BE COPIED.

CA K.1 BLM Unit 1 C p59-90 V3.indd 86 10/03/2017 9:44:01 AM

NAME _____ DATE _____

Colouring 1, 2, and 3 Fish

- ☐ Colour 1 blue.
- ☐ Colour 2 yellow.
- ☐ Colour 3 orange.

1.

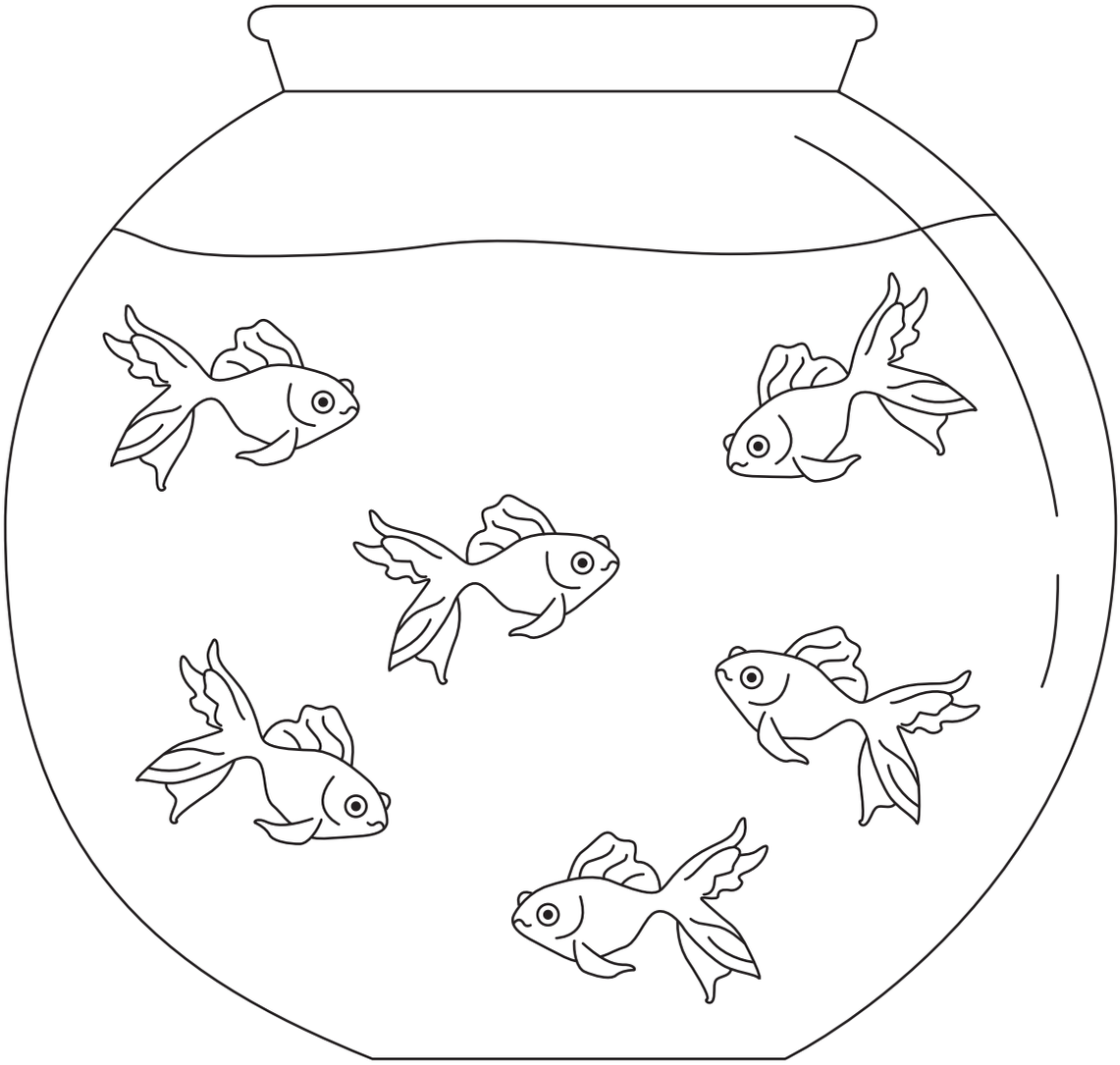

COPYRIGHT © 2017 JUMP MATH: TO BE COPIED.

CA K.1 BLM Unit 1 C p59-90 V3.indd 87 10/03/2017 9:44:02 AM

NAME _____ DATE _____

Finding the Hidden Number 4

☐ Trace the number 4.

1.

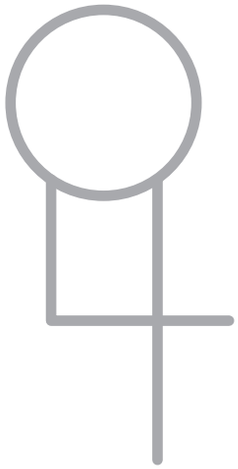

2.

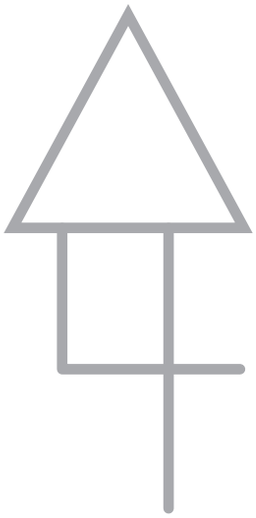

3.

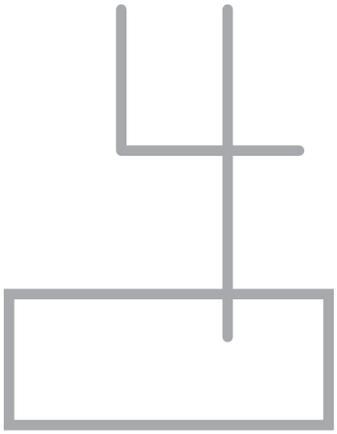

4.

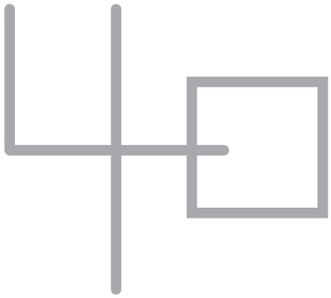

COPYRIGHT © 2017 JUMP MATH: TO BE COPIED.

CA K.1 BLM Unit 1 C p59-90 V3.indd 88 10/03/2017 9:44:02 AM

NAME _____ DATE _____

Finding the Hidden Number 5

☐ Trace the number 5.

1.

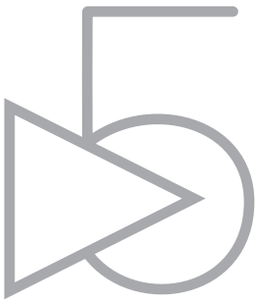

2.

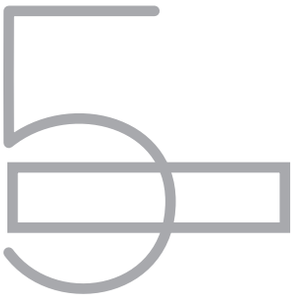

3.

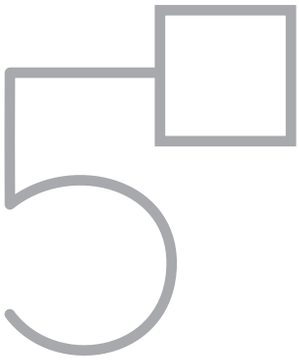

4.

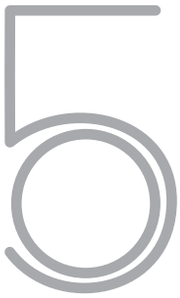

COPYRIGHT © 2017 JUMP MATH: TO BE COPIED.

CA K.1 BLM Unit 1 C p59-90 V3.indd 89 10/03/2017 9:44:02 AM

NAME _____ DATE _____

Colouring the Group

☐ Colour the correct group.

1.

3 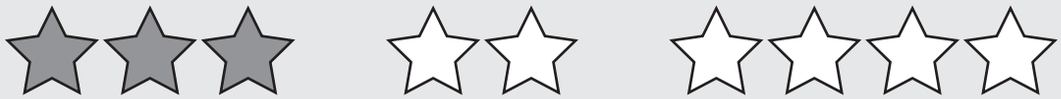

2.

2 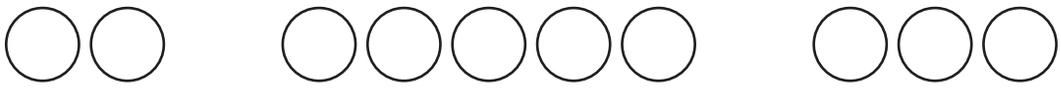

3.

4 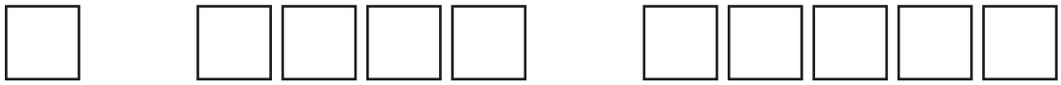

4.

1 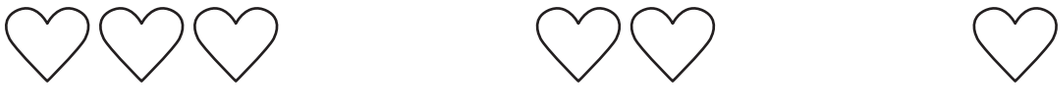

5.

5 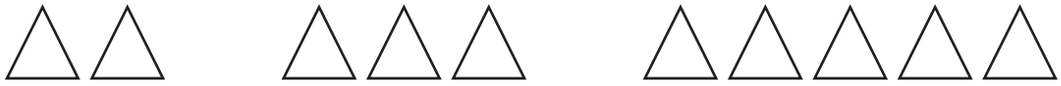

COPYRIGHT © 2017 JUMP MATH: TO BE COPIED.

CA K.1 BLM Unit 1 C p59-90 V3.indd 90 10/03/2017 9:44:02 AM